LO: Comparing capacity

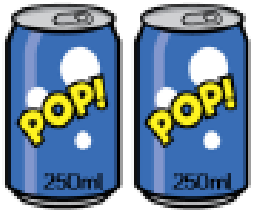

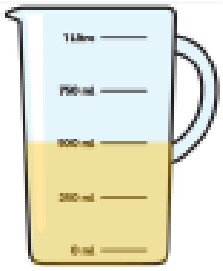

Complete the sentences.

☐ cans of pop are equal to ☐ jug of orange juice.

1 can of pop is equal to ☐ jug of orange juice.

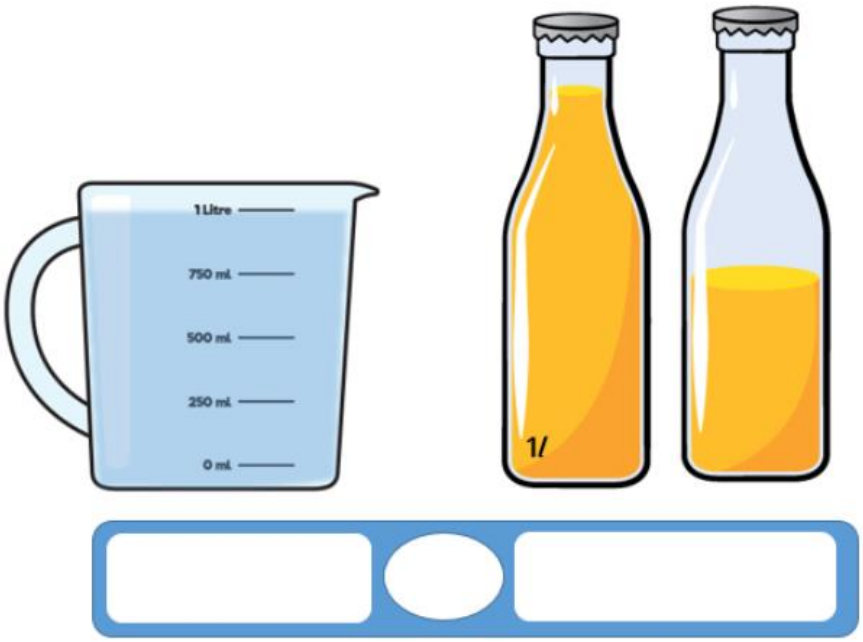

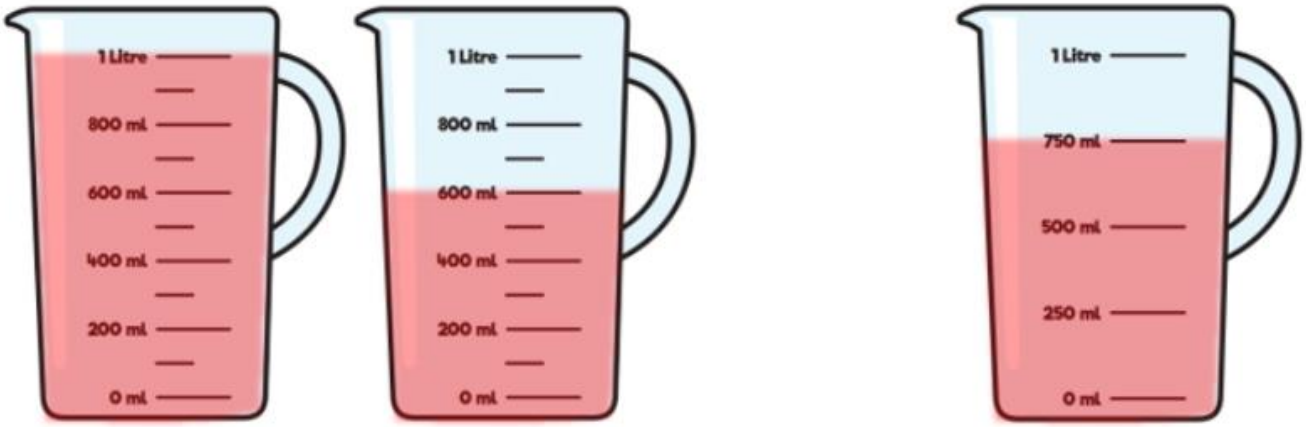

Use <, > or = to compare the capacity of each pair of containers.

l and *ml*

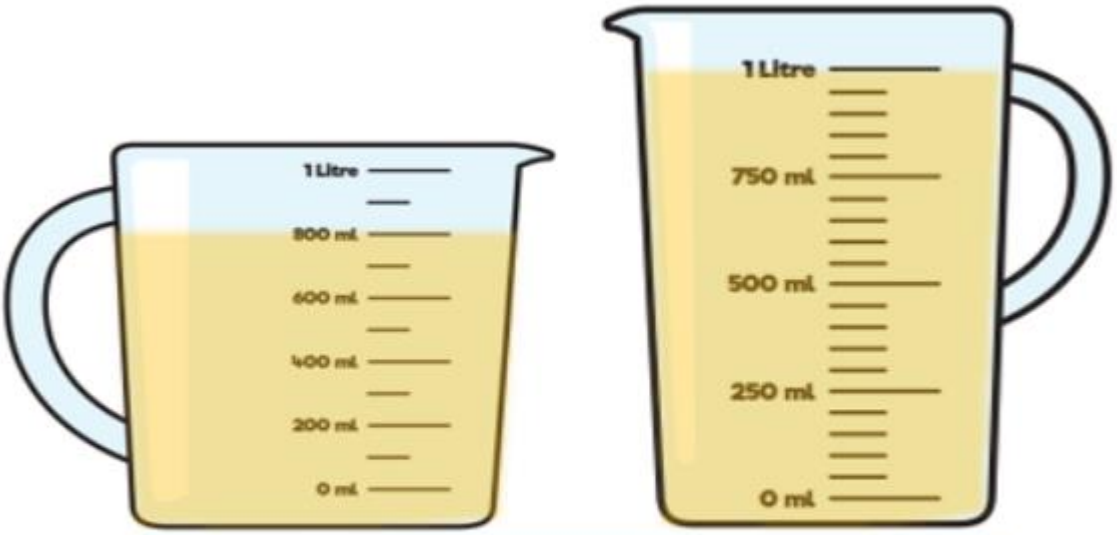

750*ml*

800ml

1l

Lilia has 3 bottles of water with 500 *ml* in each.
Sophie has one bottle of water with 1 and a half *l* in it.
Who has the most water?
Can you prove it?