Breaking Arrays

- These large arrays have been broken up into two smaller arrays to help calculate their size. Calculate the size of the two smaller arrays and add them together to calculate the TU X U number sentence.

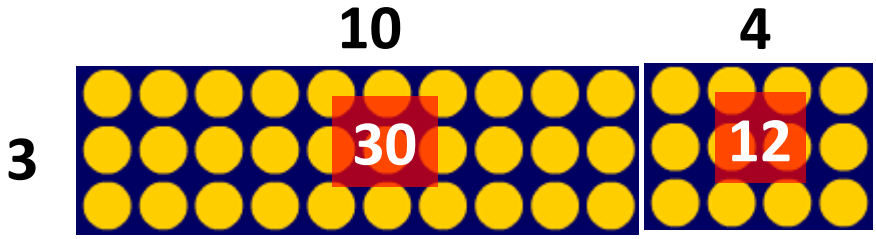

14 x 3 = 42

30 + 12 = 42

1.

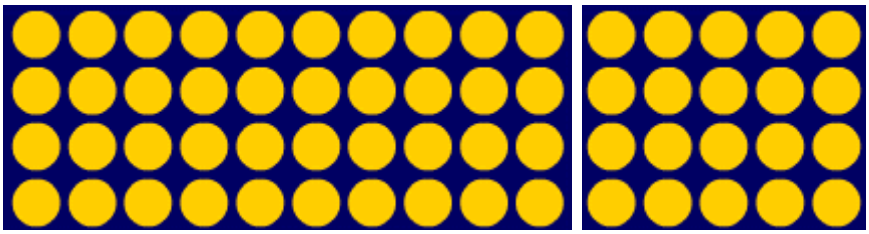

15 x 4 =

2.

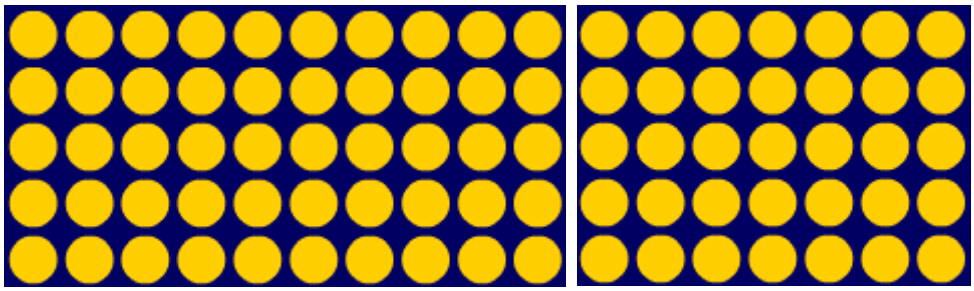

17 x 5 =

© Lancashire County Council (2015)

3.

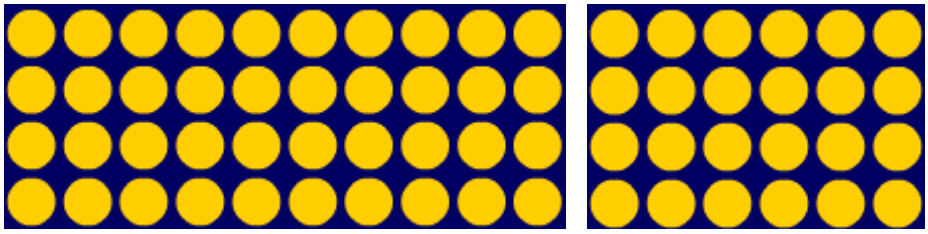

16 x 4 =

4.

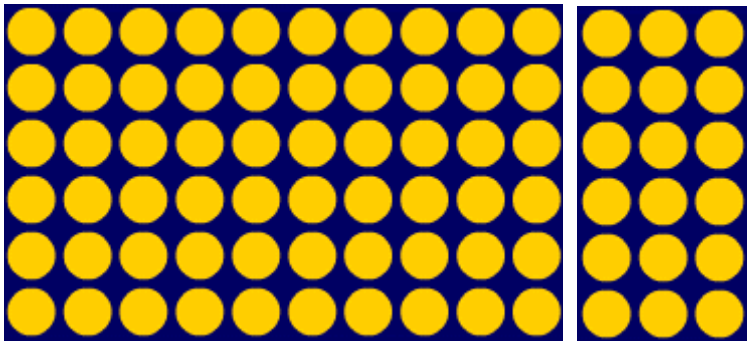

13 x 6 =

5.

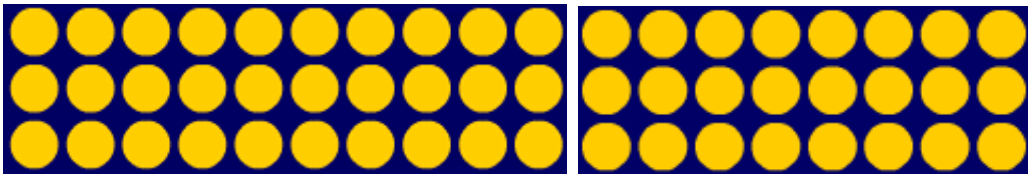

18 x 3 =

© Lancashire County Council (2015)