How Many Lollies?

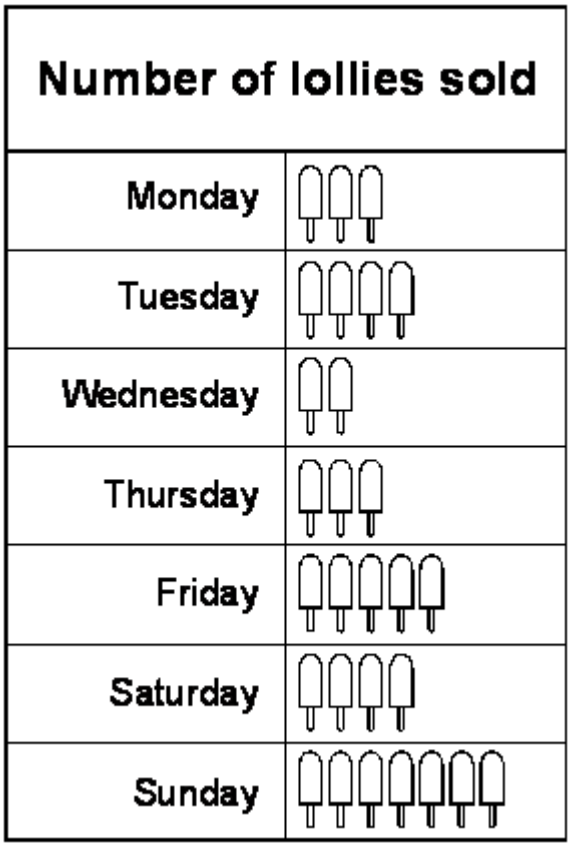

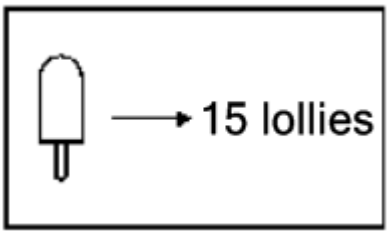

- Look at the following pictogram.

- Calculate how many lollies were sold on each day.

© Lancashire County Council (2015)