Acute, Obtuse or Right Angles

Insert one of the symbols below into each box and decide whether each angle is acute, obtuse or a right angle. The first one has been done for you.

<	>	=

e.g.	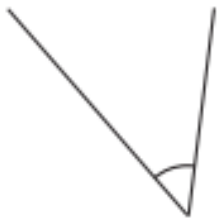		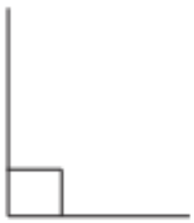
	Acute	<	Right angle
1.	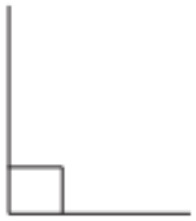		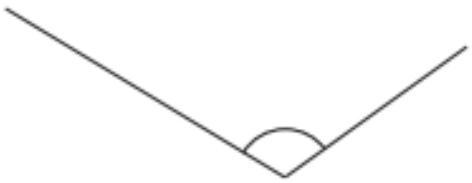
2.	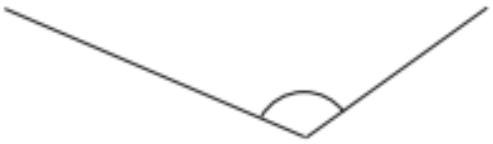		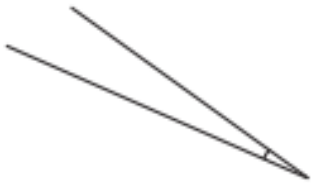
3.	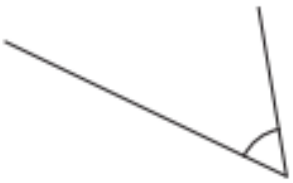		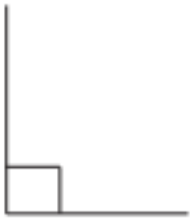

4.	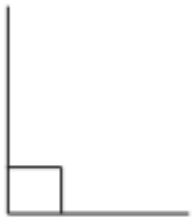		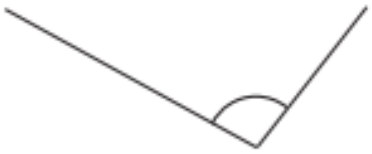
5.	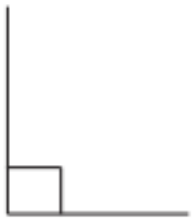		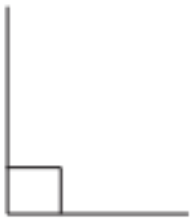
6.	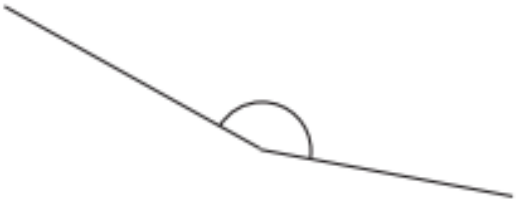		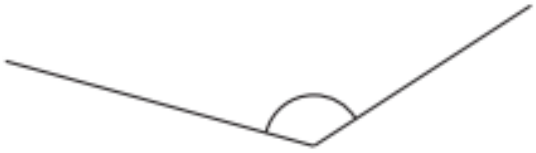
7.	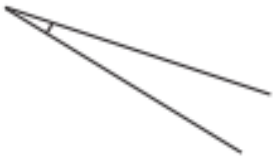		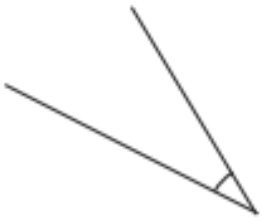
8.	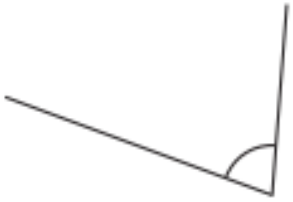		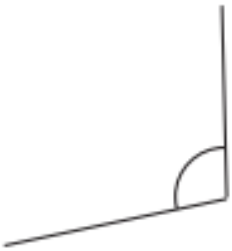